NAME _____ DATE _____

CAMPARING THE NUMBERS

Count the objects and fill in the number bond and place value chart. Complete the sentences to add the tens and ones.

1) 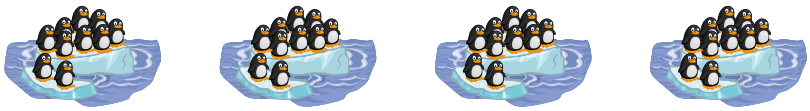

4 x 10 = 40

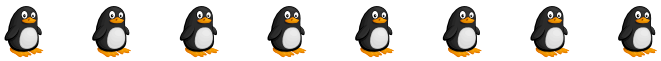

8 x 1 = 8

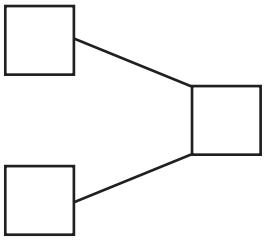

40 + 8 = ____.

How much 48 is more than 40 ? Ans: ____.

---

2) 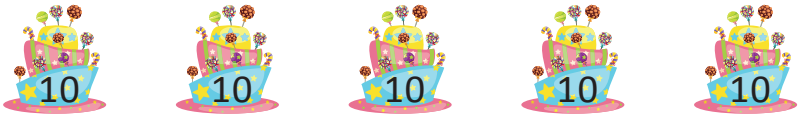

5 x 10 = 50

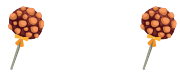

2 x 1 = 2

Tens	Ones

50 + 2 = ____.

How much 52 is more than 50 ? Ans: ____.

---

3) 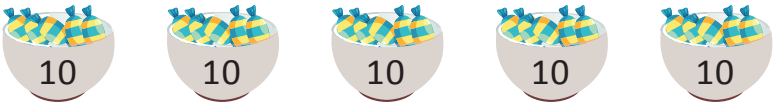

8 x 10 = 80

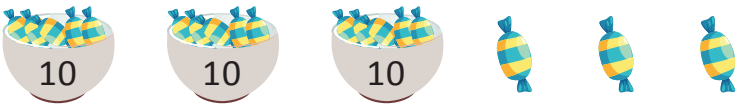

3 x 1 = 3

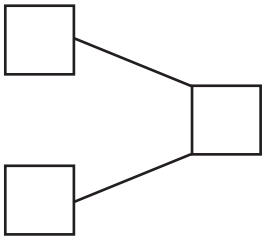

80 + 3 = ____.

How much 83 is more than 80 ? Ans: ____.

---

4) 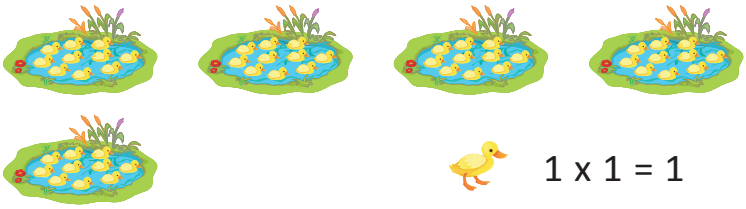

5 x 10 = 50

1 x 1 = 1

Tens	Ones

50 + 1 = ____.

How much 51 is more than 50 ? Ans: ____.

edubuzzkids.com © 2013. All Rights Reserved.